Unit 4: Multiplication and Division

Lesson 8: Modelling Division – Practice Questions

1. Figure out how many groups there are and then write a division sentence. The first one is done for you.

Make groups of 3	Make groups of 2.	Make groups of 4.	Make groups of 1.
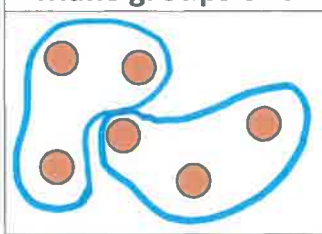	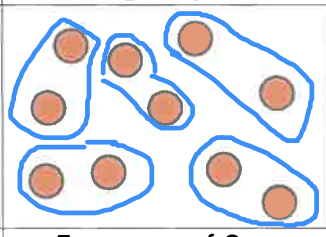	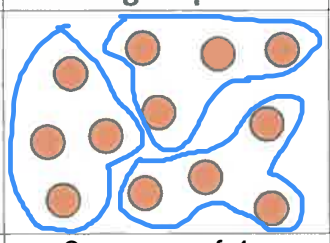	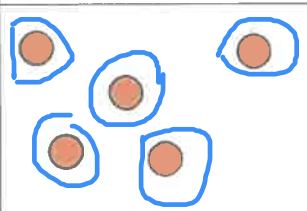
2 groups of 3 6 ÷ 3 = 2	5 groups of 2 10 ÷ 2 = 5	3 groups of 4 12 ÷ 4 = 3	5 groups of 1 5 ÷ 1 = 5

2. Figure out how many items are in each group and then write a division sentence. The first one is done for you.

Make 4 equal groups.	Make 3 equal groups.	Make 2 equal groups.	Make 1 equal group.
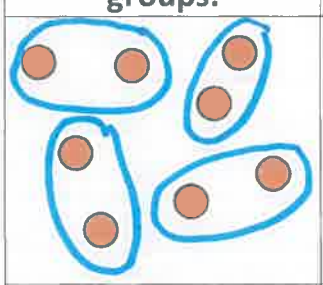	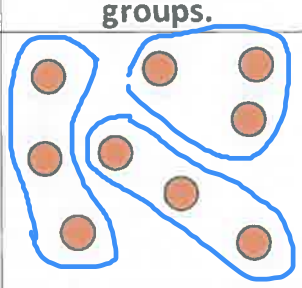	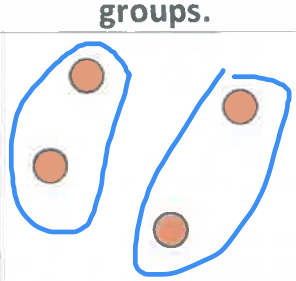	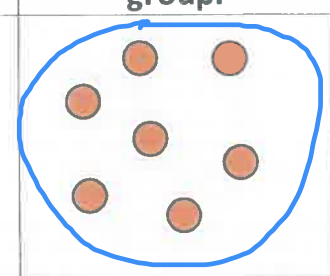
4 groups of 2 8 ÷ 4 = 2	3 groups of 3 9 ÷ 3 = 3	2 groups of 2 4 ÷ 2 = 2	1 group of 7 7 ÷ 1 = 7

3. Juan has 32 Pokémon erasers and he shares them equally with three friends (*4 people altogether*). How many Pokémon erasers does each person get?

pictures	numbers	words
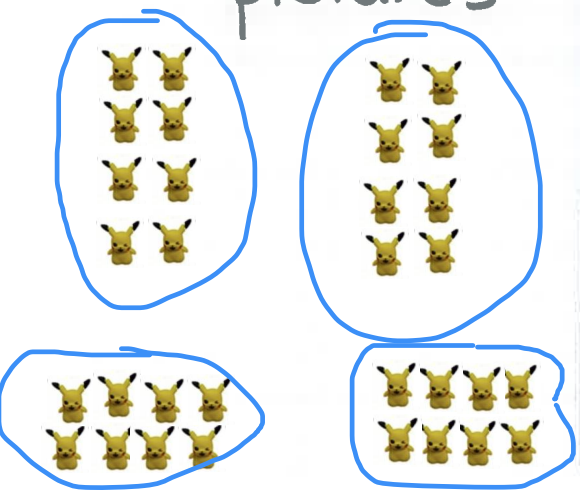	4 groups of 8 32 ÷ 4 = 8	Juan and his friends get 8 Pokemon erasers each.

4. Levana has 24 apples and she puts them into bags. Each bag has six apples inside. How many bags did Levana pack?

pictures	numbers	words
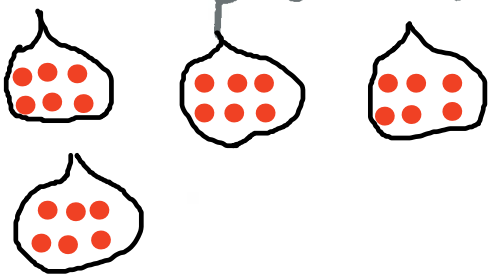	4 groups of 6 $24 \div 6 = 4$	Levana has got 4 bags of apples, with 6 apples in each bag.